Tuesday 30th March 2021

The season is winter.

Use the tracing paper to practise tracing your alphabet using letter join. ☺

Kelly the koala	Emily the elephant	Albert the armadillo	Sadie the squirrel	The monkeys
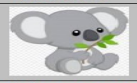	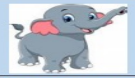	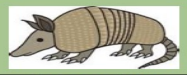	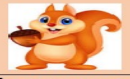	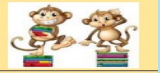
To be curious	To concentrate	To be resilient	To co-operate	To self improve/ continuously improve
• asks questions • notices things • looks for patterns and connections; • thinks of possible reasons • researches • ponders – what if…?; • is creative	• manages distractions • gets lost in their learning • breaks things down into smaller steps • focuses on one thing at a time • looks for patterns and connections • plans and thinks things through • jots things down to help them think	• uses a growth mindset • does not worry if it goes wrong • learns from their mistakes • is excited to try new things	• listens to others • explains things to help others • is kind when you disagree; is tolerant • works together	• keeps reviewing their learning • improves one thing first • tries to be better than last time • takes small steps • does not compare themselves to anybody el

https://www.youtube.com/watch?v=W8CEOlAOGas

Tuesday 30th March 2021

Buddy Reading and Common Exception word practice.

If it is your reading day, have you reading record ready too.

Mental Maths

30.3.2021

34 + 27 =

29 + 12 =

45 + 28 =

34 – 25 =

37 – 12 =

27 + 52 =

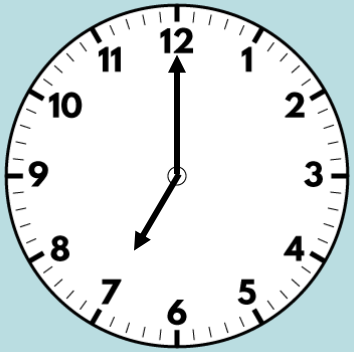

1) How many sides does a hexagon have?

2) How many more children have dogs than cats?

Pets	Tally
Cats	𝍸 𝍸 I
Dogs	𝍸 𝍸 𝍸

3) Divide 45 by 5

4) Subtract 12 from 43

Year 2 | Week 5 | Day 4

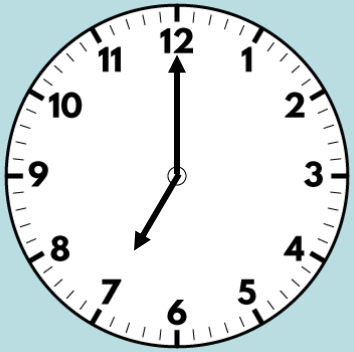

1) How many sides does a hexagon have? 6

2) How many more children have dogs than cats?

Pets	Tally
Cats	𝍸 𝍸 I
Dogs	𝍸 𝍸 𝍸

4

3) Divide 45 by 5 9

4) Subtract 12 from 43 31

Maths

30.3.2021

T.C.- To understand the properties of shape.

M1 – Identify and describe the properties of 2D shapes, including the number of sides and line symmetry in a vertical line.

Context – Lines of symmetry.

https://vimeo.com/508430942

Kelly the koala	Emily the elephant	Albert the armadillo	Sadie the squirrel	The monkeys
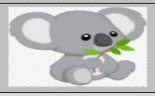	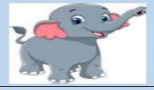	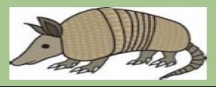	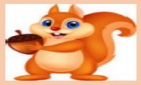	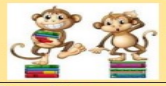
To be curious	To concentrate	To be resilient	To co-operate	To self improve/ continuously improve
• asks questions • notices things • looks for patterns and connections; • thinks of possible reasons • researches • ponders – what if...?; • is creative	• manages distractions • gets lost in their learning • breaks things down into smaller steps • focuses on one thing at a time • looks for patterns and connections • plans and thinks things through • jots things down to help them think	• uses a growth mindset • does not worry if it goes wrong • learns from their mistakes • is excited to try new things	• listens to others • explains things to help others • is kind when you disagree; • is tolerant • works together	• keeps reviewing their learning • improves one thing first • tries to be better than last time • takes small steps • does not compare themselves to anybody el

Maths

30.3.2021

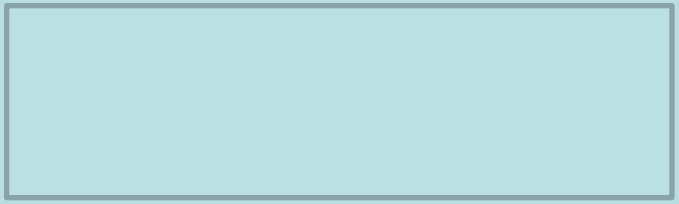

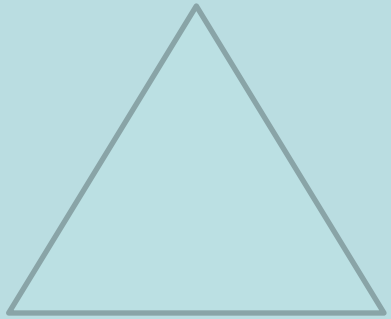

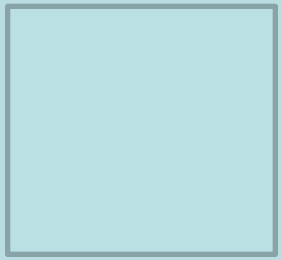

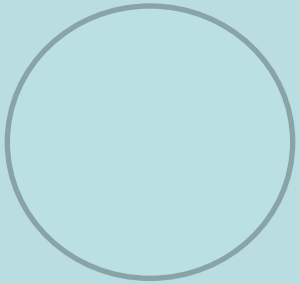

How many sides and vertices have these shapes got?

Maths

30.3.2021

What does a vertical line look like?

(model)

What does a horizontal line look like?

(model)

Maths

30.3.2021

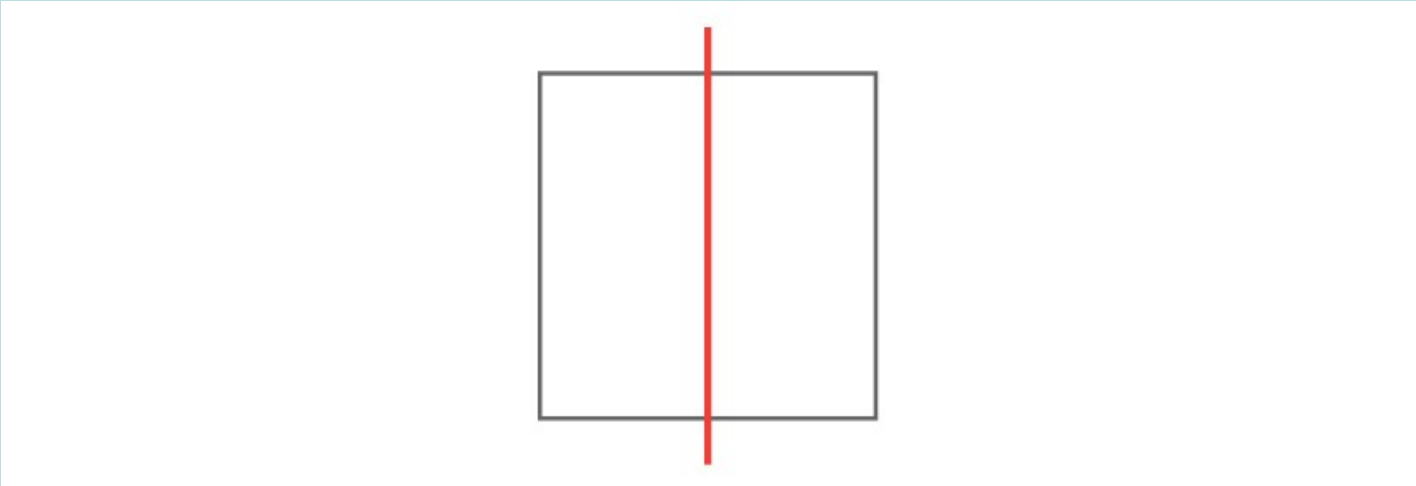

This shape has got a vertical line of symmetry.

What do you notice about each side of the red line?

Maths

30.3.2021

Which shapes have a vertical line of symmetry and which do not?

3

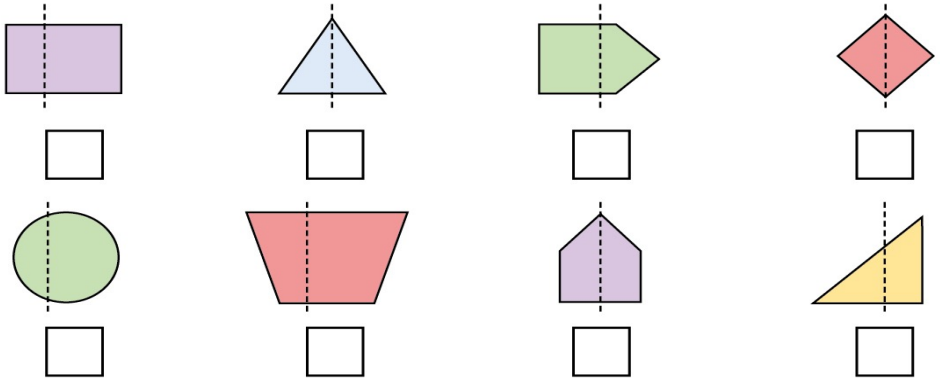

Annie is drawing a vertical line of symmetry on some shapes.
Tick the shapes that have a correct line of symmetry.

Talk to a partner about any mistakes Annie has made.

© White Rose Maths 2019

Maths

30.3.2021

You will need to draw or draw around a shape.

How do you know if a shape is symmetrical?

- Try folding it in half
- Cut out and then down the dotted line and place on top – are they the same?
- Choose 2 colours – colour one side of the dotted line one colour and one another – do they look the same size?

Your turn, try the shapes on your worksheet (you may need to draw them larger).

Spellings/Handwriting

Tuesday 30th March 2021

Blue/Green – wrap, wrong, wriggle, wrestle, wrinkle, wreck, wrist, wrote, write, wren

Yellow - sugar, eye, could, would, should

Spellings

Tuesday 30th March 2021

Roll and Spell

If you don’t have a dice, put numbers on pieces of paper and put in a mug, then pull out a number, spell that word.

English

Tuesday 30th March 2021

Grammar Recap

- What is an expanded noun phrase?
- What type of sentence is it?

(statement, question, exclamation, command)

- Easter Comprehension

Kelly the koala	Emily the elephant	Albert the armadillo	Sadie the squirrel	The monkeys
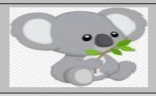	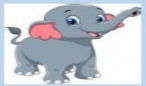	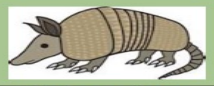	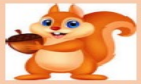	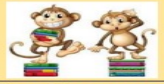
To be curious	To concentrate	To be resilient	To co-operate	To self improve/ continuously improve
• asks questions • notices things • looks for patterns and connections; • thinks of possible reasons • researches • ponders – what if…?; • is creative	• manages distractions • gets lost in their learning • breaks things down into smaller steps • focuses on one thing at a time • looks for patterns and connections • plans and thinks things through • jots things down to help them think	• uses a growth mindset • does not worry if it goes wrong • learns from their mistakes • is excited to try new things	• listens to others • explains things to help others • is kind when you disagree; is tolerant • works together	• keeps reviewing their learning • improves one thing first • tries to be better than last time • takes small steps • does not compare themselves to anybody el

English

Tuesday 30th March 2021

Expanded noun phrase.

Adds more detail to the noun by adding one or more adjectives. It can also add detail by saying where the noun is.

Eg. The tall, green tree was next to the small house.

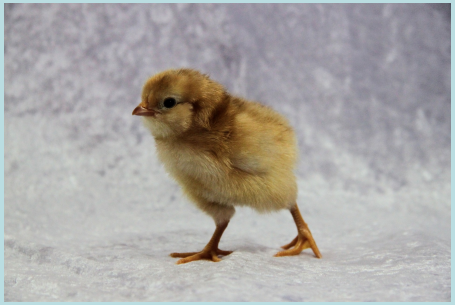

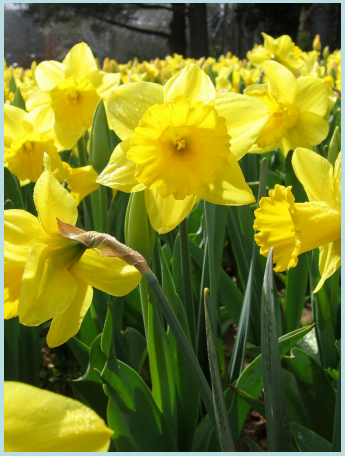

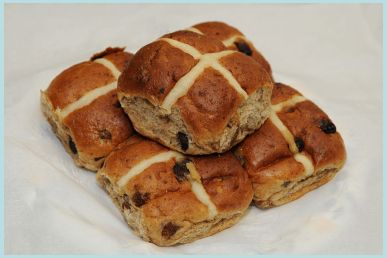

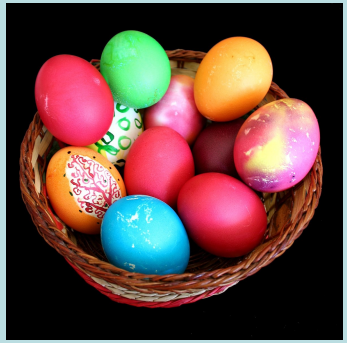

Write an expanded noun phrase for each of these pictures.

English

Tuesday 30th March 2021

Decide which of these sentences is an exclamation, a question, a command and a statement.

The Easter Bunny hides chocolate eggs on Easter Sunday.

Do you like chocolate?

What a fantastic Easter present this is!

Go and find the Easter eggs.

Can you write any of your own?

English

Tuesday 30th March 2021

Blue and Green Group

Complete the Easter Comprehension

(underneath the power point)

Yellow Group

Complete Phase 3 Easter Pictures.

(underneath the power point)

Lunchtime ☺

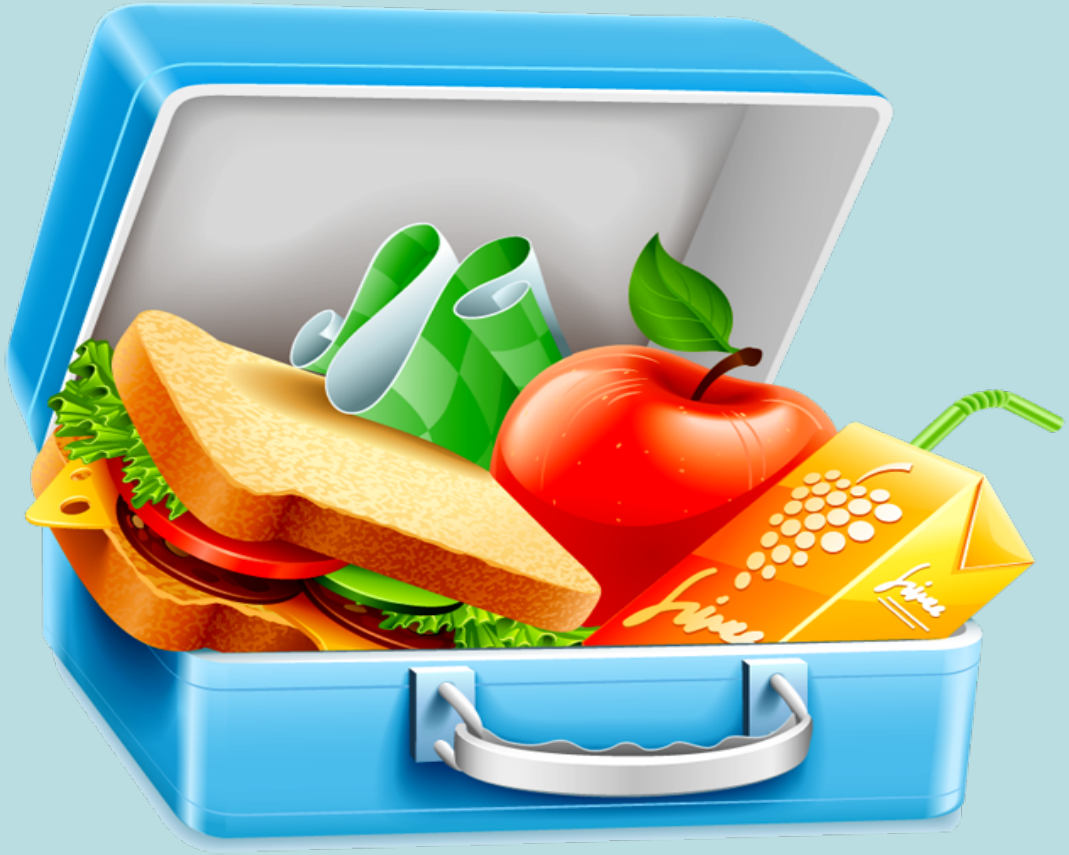

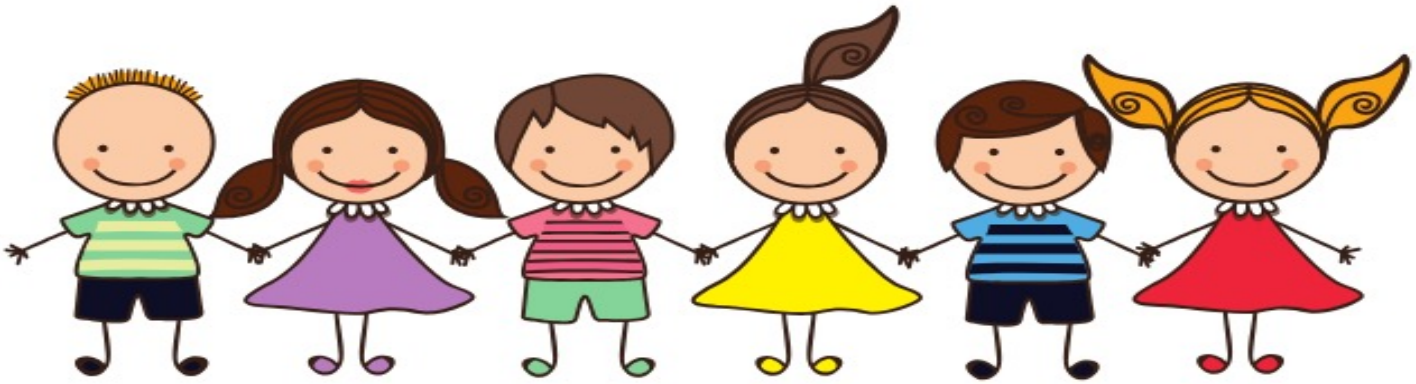

Class Assembly

Our Guided Reading Text is George’s Marvellous Medicine

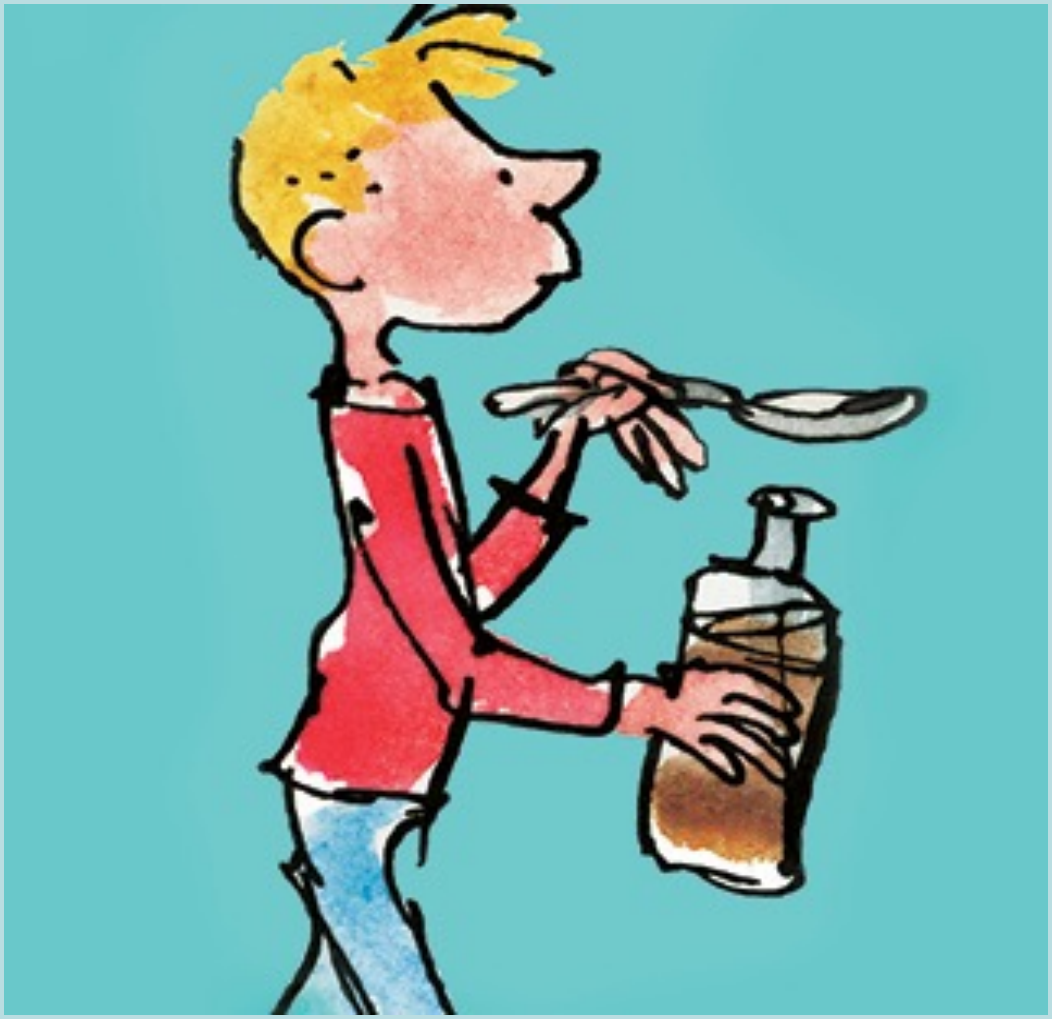

Class Reading

Tuesday 30th March 2021

Read Chapter Twenty two – end.

What happened to Mike Teavee?

What does Charlie win?

What do the other children get?

Kelly the koala	Emily the elephant	Albert the armadillo	Sadie the squirrel	The monkeys
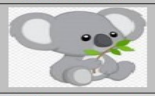	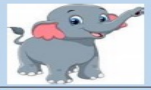	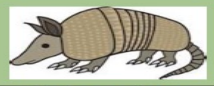	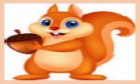	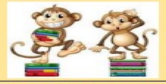
To be curious	To concentrate	To be resilient	To co-operate	To self improve/ continuously improve
• asks questions • notices things • looks for patterns and connections; • thinks of possible reasons • researches • ponders – what if…?; • is creative	• manages distractions • gets lost in their learning • breaks things down into smaller steps • focuses on one thing at a time • looks for patterns and connections • plans and thinks things through • jots things down to help them think	• uses a growth mindset • does not worry if it goes wrong • learns from their mistakes • is excited to try new things	• listens to others • explains things to help others • is kind when you disagree; is tolerant • works together	• keeps reviewing their learning • improves one thing first • tries to be better than last time • takes small steps • does not compare themselves to anybody el

Class Reading

Tuesday 30th March 2021

Focus – Retrieval

True and False Activity – Which statements are true and which are false?

Mr Wonka's factory made cars.

Six children found Golden tickets.

Violet liked chocolate better than bubblegum.

Augustus was greedy.

Charlie fell down a hole in the nut room.

Mike got smaller and smaller in the television room.

The lift was made of chocolate.

Easter Craft

Tuesday 30th March 2021

Today I would like you to decorate and make an Easter basket.

What are you going to put inside?

Chocolate eggs? A chick? An Easter cake?

Maybe shred some coloured paper to put inside too.

I have added a link underneath today's powerpoint for an Easter basket.

Kelly the koala	Emily the elephant	Albert the armadillo	Sadie the squirrel	The monkeys
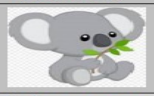	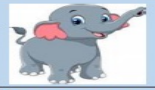	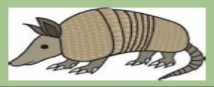	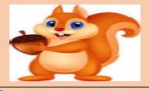	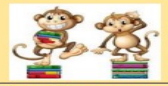
To be curious	To concentrate	To be resilient	To co-operate	To self improve/ continuously improve
• asks questions • notices things • looks for patterns and connections; • thinks of possible reasons • researches • ponders – what if...?; • is creative	• manages distractions • gets lost in their learning • breaks things down into smaller steps • focuses on one thing at a time • looks for patterns and connections • plans and thinks things through • jots things down to help them think	• uses a growth mindset • does not worry if it goes wrong • learns from their mistakes • is excited to try new things	• listens to others • explains things to help others • is kind when you disagree; is tolerant • works together	• keeps reviewing their learning • improves one thing first • tries to be better than last time • takes small steps • does not compare themselves to anybody el

StoryTime

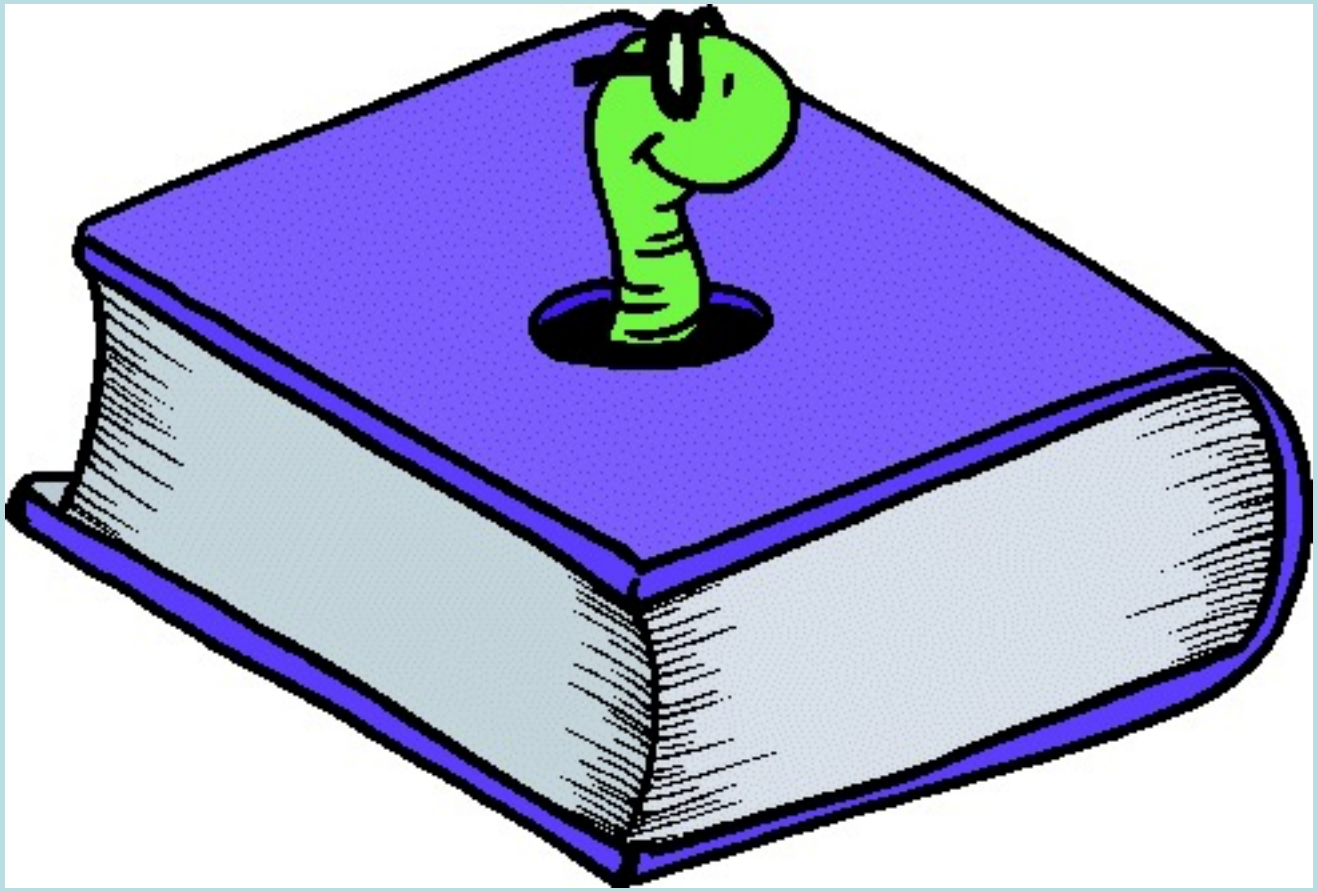

Tuesday 30th March 2021